Name: Date:

What time is it?

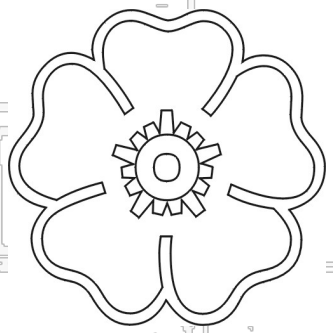

What has teeth but doesn't bite? A Comb!

A. Show the time for each clock.

1.

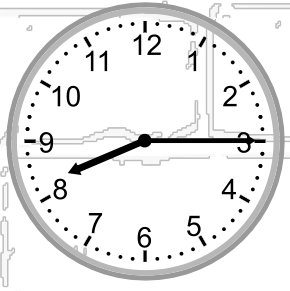

2.

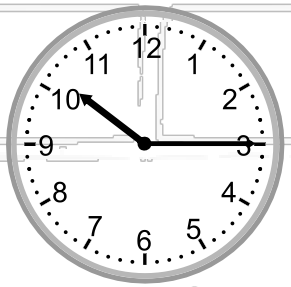

3.

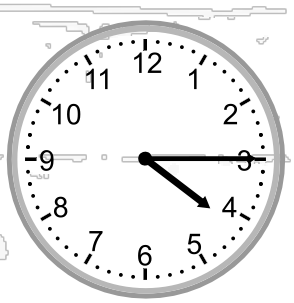

4.

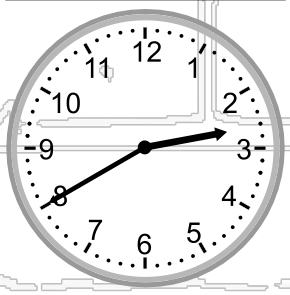

5.

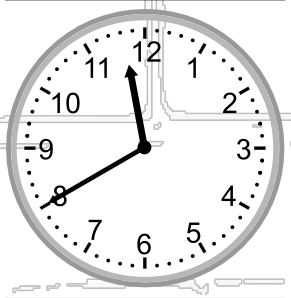

6.

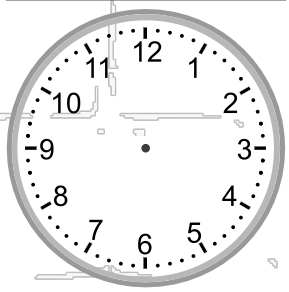

11:55

7.

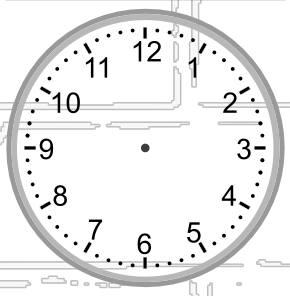

1:20

8.

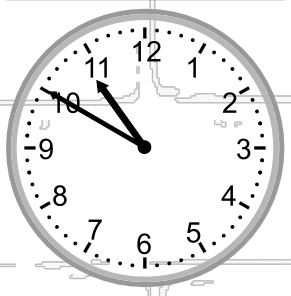

9.

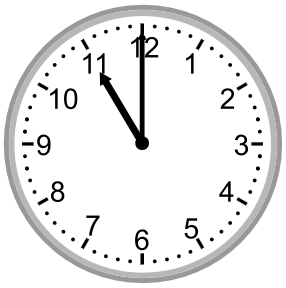

10.

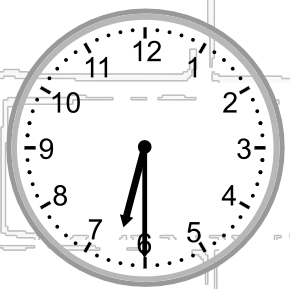

11.

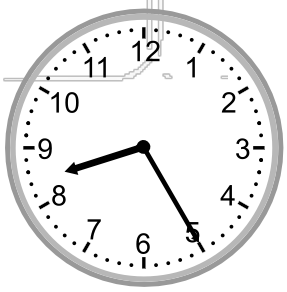

12.

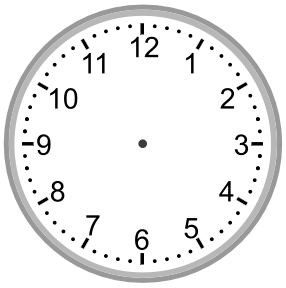

4:05