Name: _____

Friendly Numbers

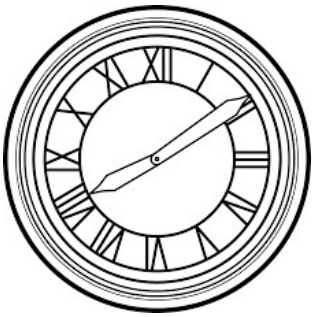

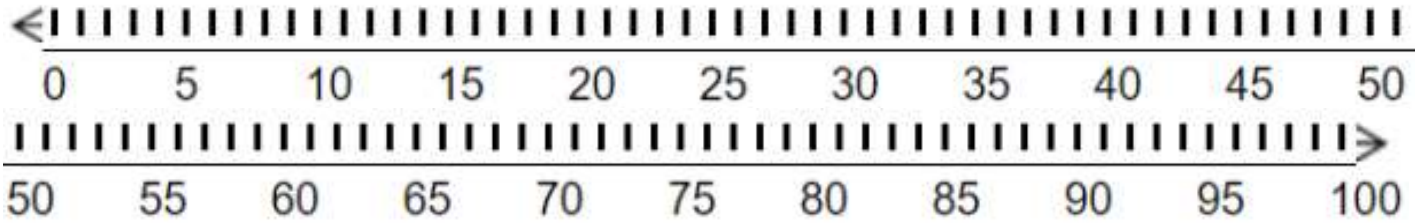

Here on Earth it's always true that a day follows a day. But in what place does yesterday always follow today? In a Dictionary!

Round to the nearest 10.

1. 45 = _____
2. 83 = _____
3. 40 = _____
4. 9 = _____
5. 85 = _____
6. 23 = _____
7. 99 = _____
8. 98 = _____
9. 66 = _____
10. 48 = _____
11. 14 = _____
12. 86 = _____

Draw the clock hands to show the passage of time.

13.

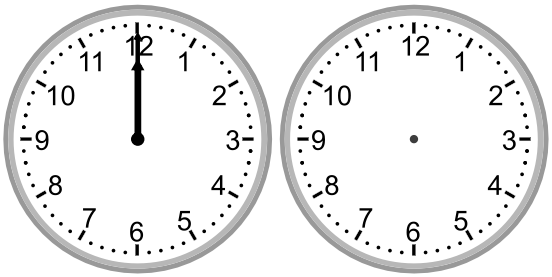

What time will it be in 5 hours 45 minutes?

14.

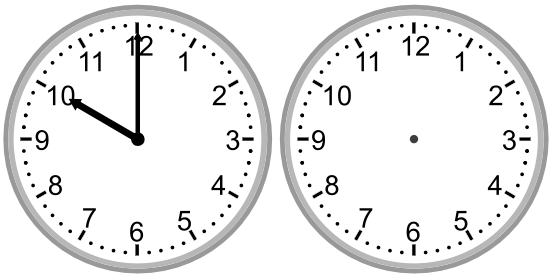

What time will it be in 1 hour 30 minutes?