Name:

Where has the time gone?

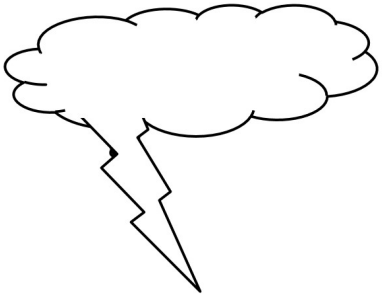

Fact: Lightning can and often does strike the same place twice.

Show the time for each clock.

1.

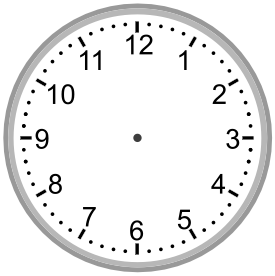

2:05

2.

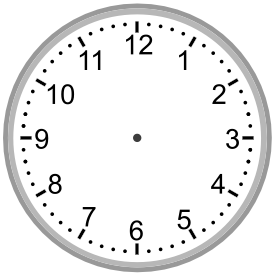

5:55

3.

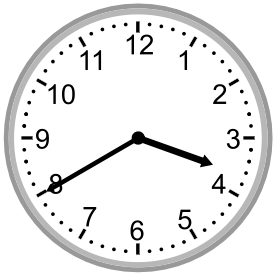

Draw the clock hands to show the passage of time.

4.

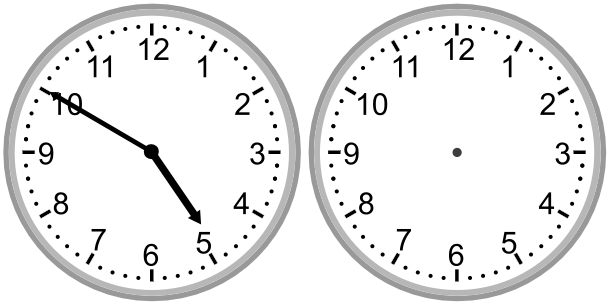

What time will it be in 3 hours 45 minutes?

5.

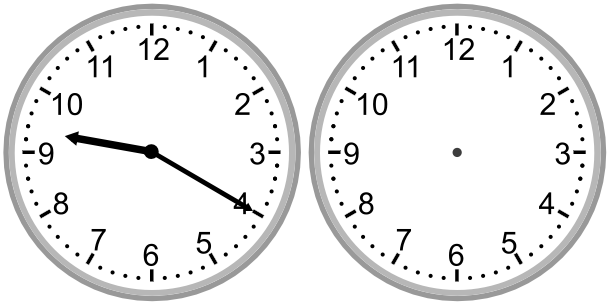

What time will it be in 5 hours 35 minutes?

6.

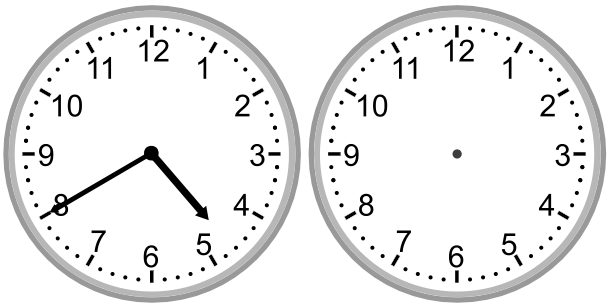

What time was it 2 hours 0 minutes ago?

7.

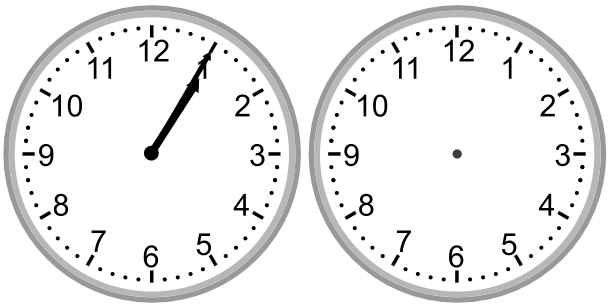

What time was it 5 hours 40 minutes ago?