Name:_____

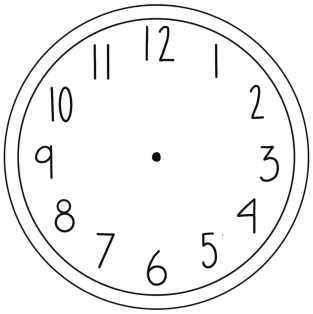

Start Time

Directions: Label each number line and use it to solve each problem. Draw a dot on the line where you've found and labeled the start time.

1.)

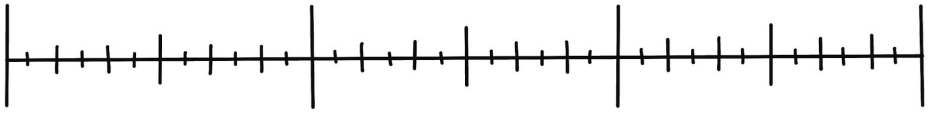

Connor was getting ready for school this morning. It took him 45 minutes to finish getting ready. If he finished getting ready at 8:30 am, when did he **start** getting ready?

2.)

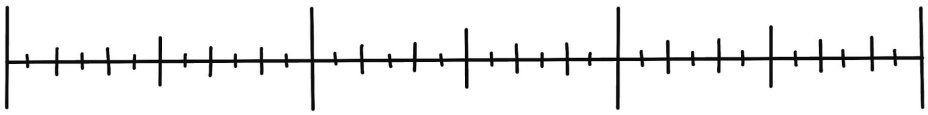

Logan is having a party! Woohoo! If the party is 1 hour and 30 minutes long and it ends at 4:00 pm, when does the party **start**?

3.)

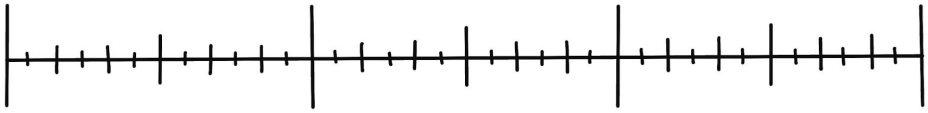

Zane went to the zoo last week. He spent 2 hours and 35 minutes at the zoo. If it was 1:00 pm when he left the zoo, what time did he **arrive** at the zoo?